KEŞİF TAKIMI

TATİLDE

12 Günlük Plan

MÜFREDATA TAM UYUMLU

1. DÖNEM TEKRARI

ÇÖZÜMLER İÇİN KAREKOD DESTEKLİ

AKIL ve ZEKA ETKİNLİKLERİ

4. SINIF

İLKOKULLUYUM YAYINLARI

BİRLEŞTİR BOYA

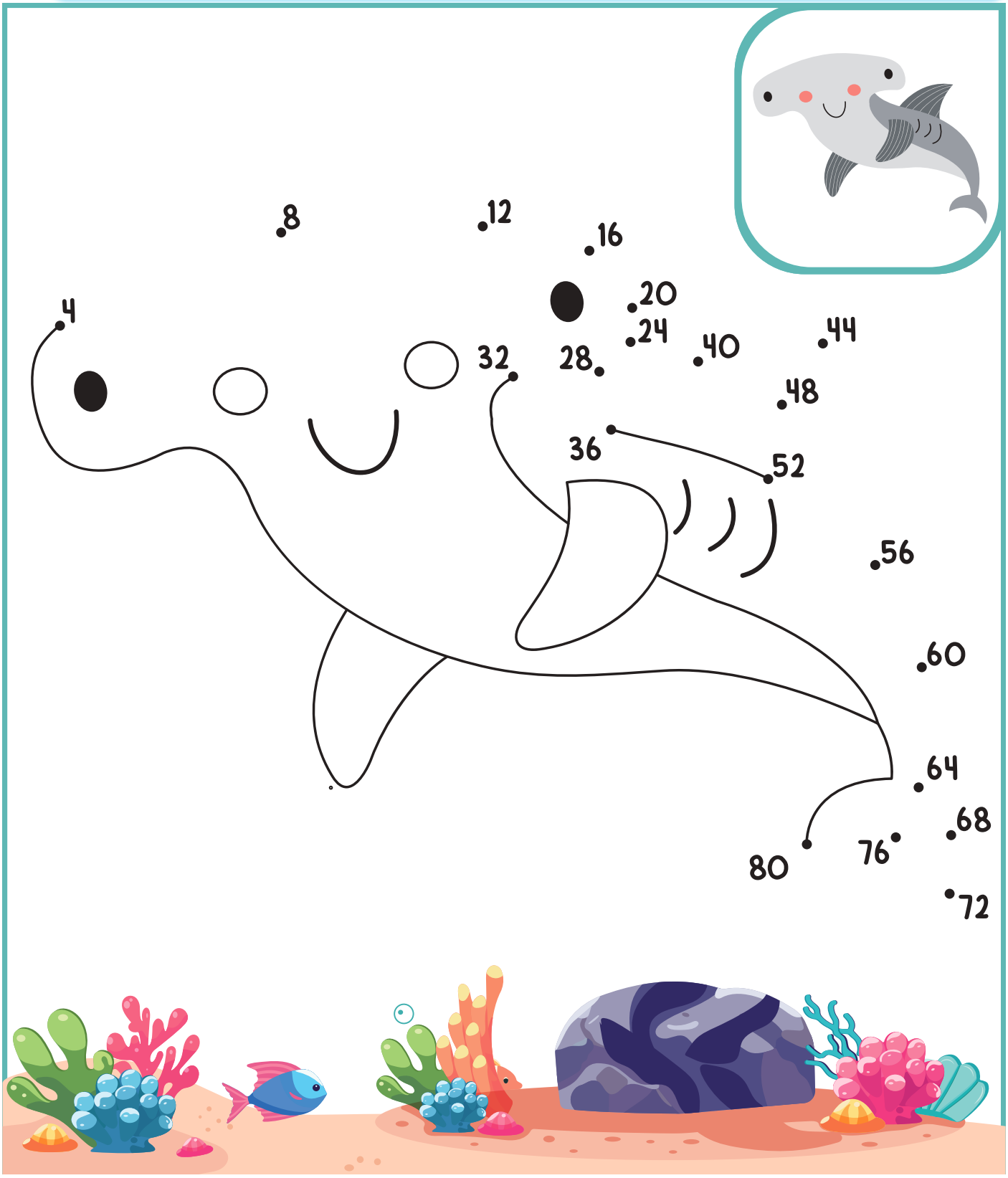

4'ten başlayıp ileri doğru dörder dörder sayarak noktaları birleştirelim ve oluşan şekli belirtilen renklerde boyayalım.

TAKİP ET

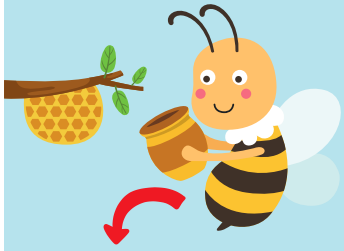

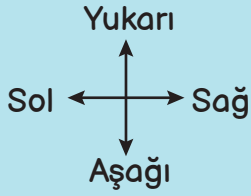

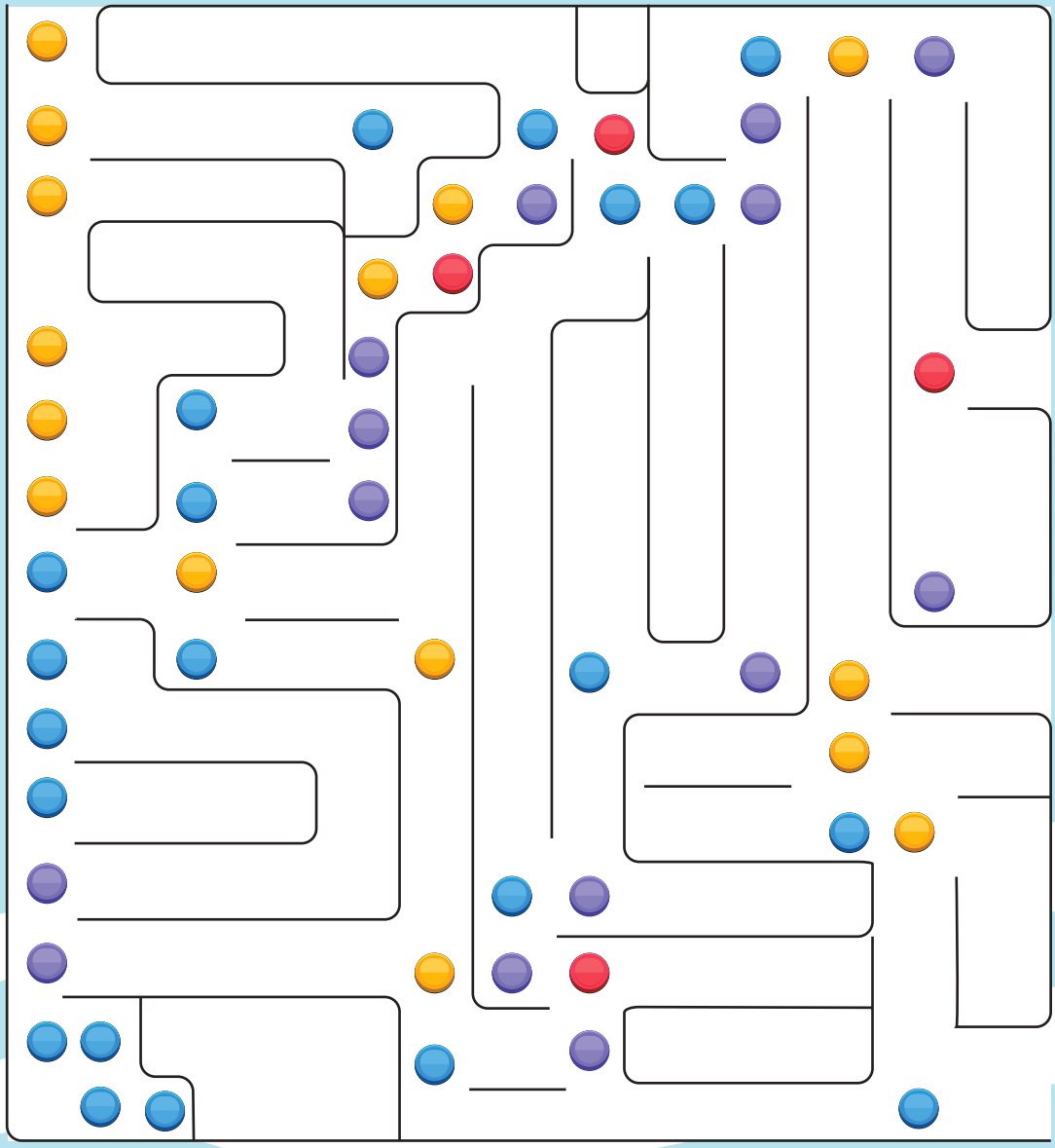

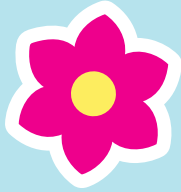

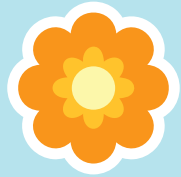

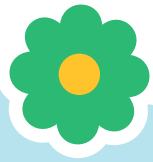

Aşağıdaki labirentte arının önüne gelen topların renklerine göre hareket edip nereye varacağını bulalım.

Yukarı git Aşağı git Sola git Sağa git

SAYILARI TAKİP ET

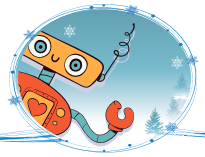

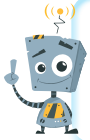

3'ten başlayarak ileri doğru üçer üçer sayarak kediyi mamaya ulaştıran yolu çizelim.

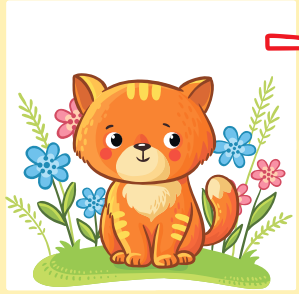

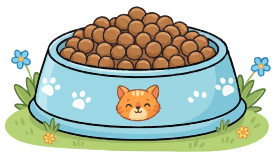

	3	6	18	36	39	42
	9	9	30	33	35	45
19	15	12	29	30	38	48
22	18	21	24	27	52	51
16	12	42	58	72	53	54
14	24	45	51	59	56	57
12	27	52	54	60	59	60
15	30	55	56	58	60	

SAYILARI BUL

Kâğıttan uçaklar üzerinde yazan sayıları uçakların yönlerine dikkat ederek tabloda bulup örnekteki gibi işaretleyelim.

1	2	3	4	5	6	7	8	9	3	5	7	8	9
8	2	8	5	7	3	4	2	4	6	9	8	2	1
7	0	1	2	3	4	5	7	8	9	1	4	5	7
6	4	2	4	6	8	7	6	5	3	7	6	9	8
4	5	4	3	2	5	3	4	2	1	4	0	8	7
5	7	6	5	7	3	2	1	4	2	8	7	6	5
1	2	3	4	0	6	8	9	7	3	2	1	4	5
7	9	8	5	6	4	3	2	1	4	3	2	1	4
0	0	0	7	6	5	4	3	2	1	4	3	2	1
7	6	5	4	3	2	4	2	6	9	8	7	6	5
8	7	6	3	2	1	4	5	3	2	1	8	4	3
9	8	7	6	5	4	3	2	1	4	3	2	1	4
7	6	5	4	3	2	1	3	4	5	2	1	4	2

826
118
132
624
787
562
222
733
607
394
000
424
178
383
567
812
585
529
514
412
645

KODLA

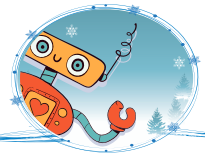

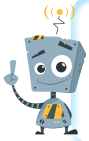

Aşağıdaki noktalı alanlarda verilen kodlamaların aynısını gösterilen boş alana kodlayalım.

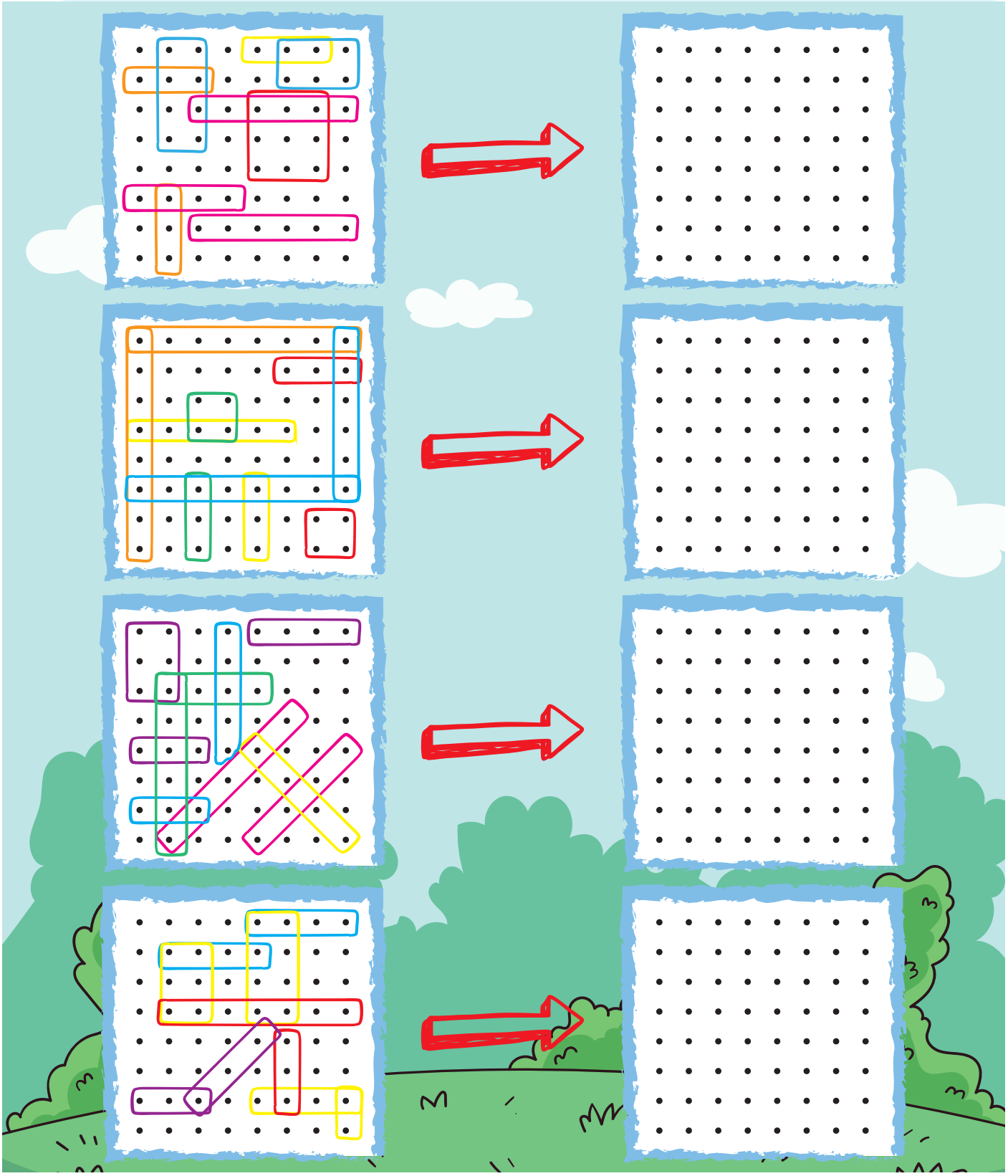

TAMAMLA

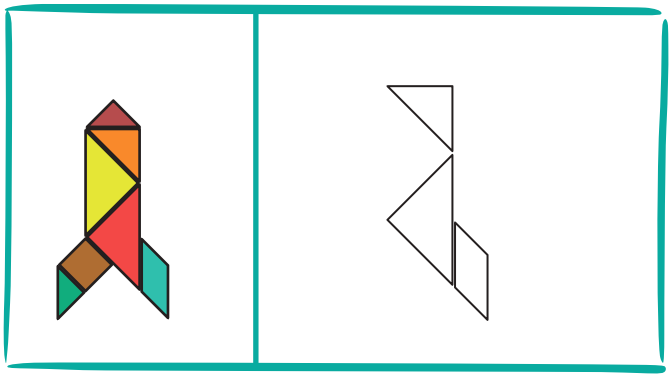

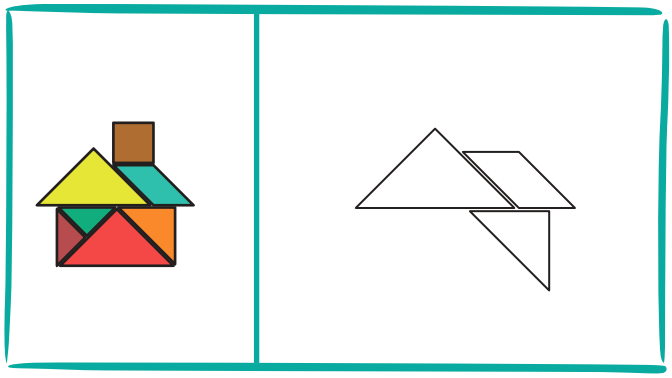

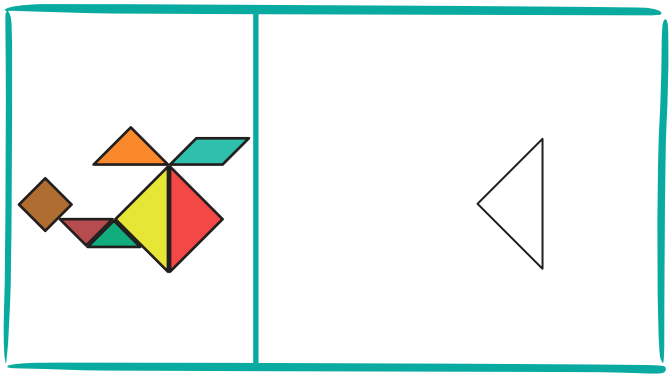

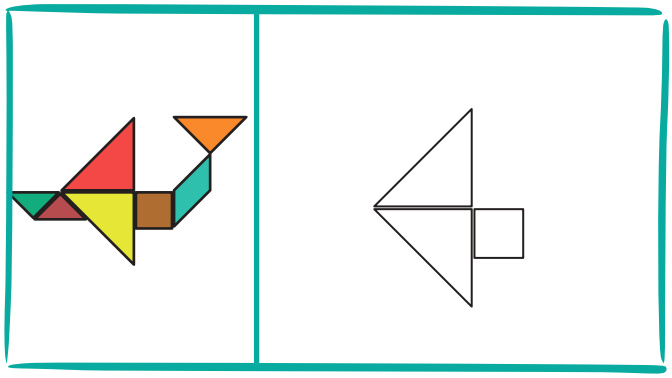

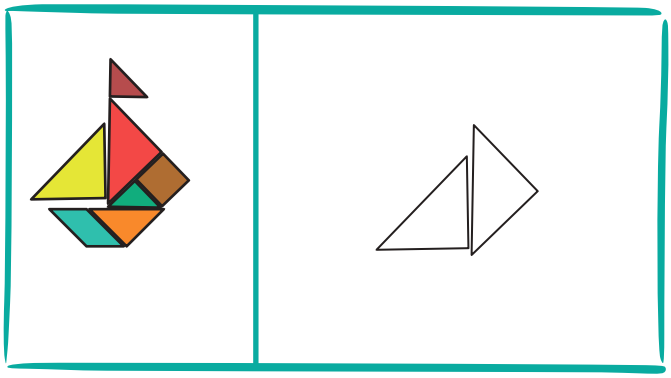

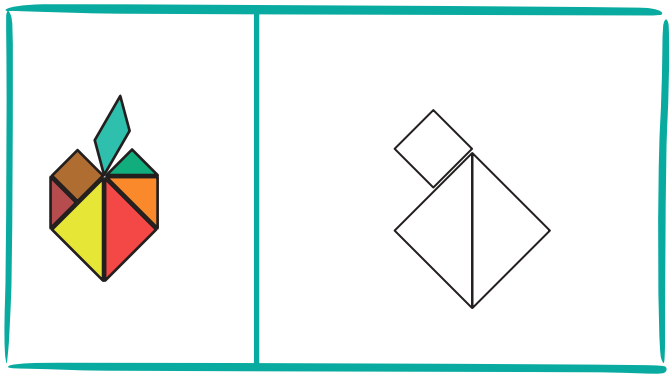

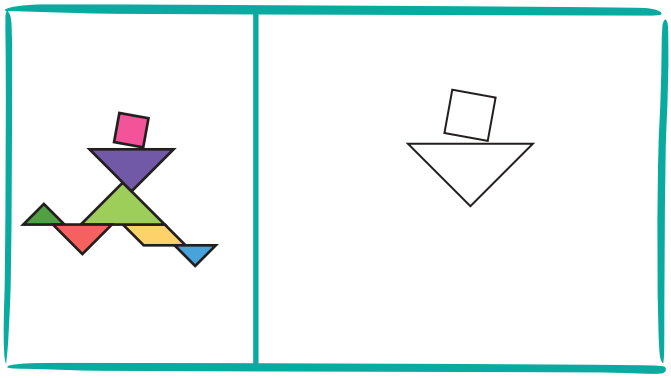

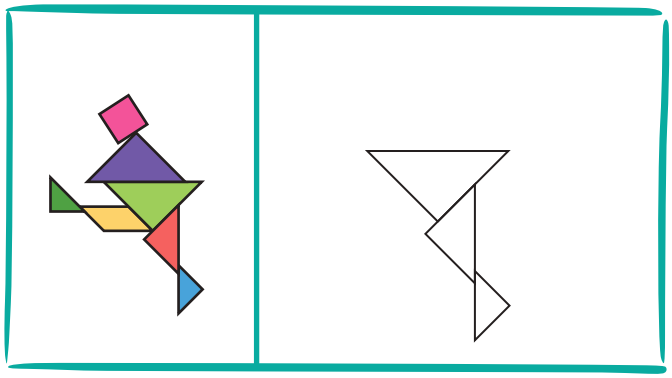

Tangram blokları ile oluşturulan şekillerin eksik parçalarını tam olan şekillere bakarak tamamlayalım.

FARKI BUL

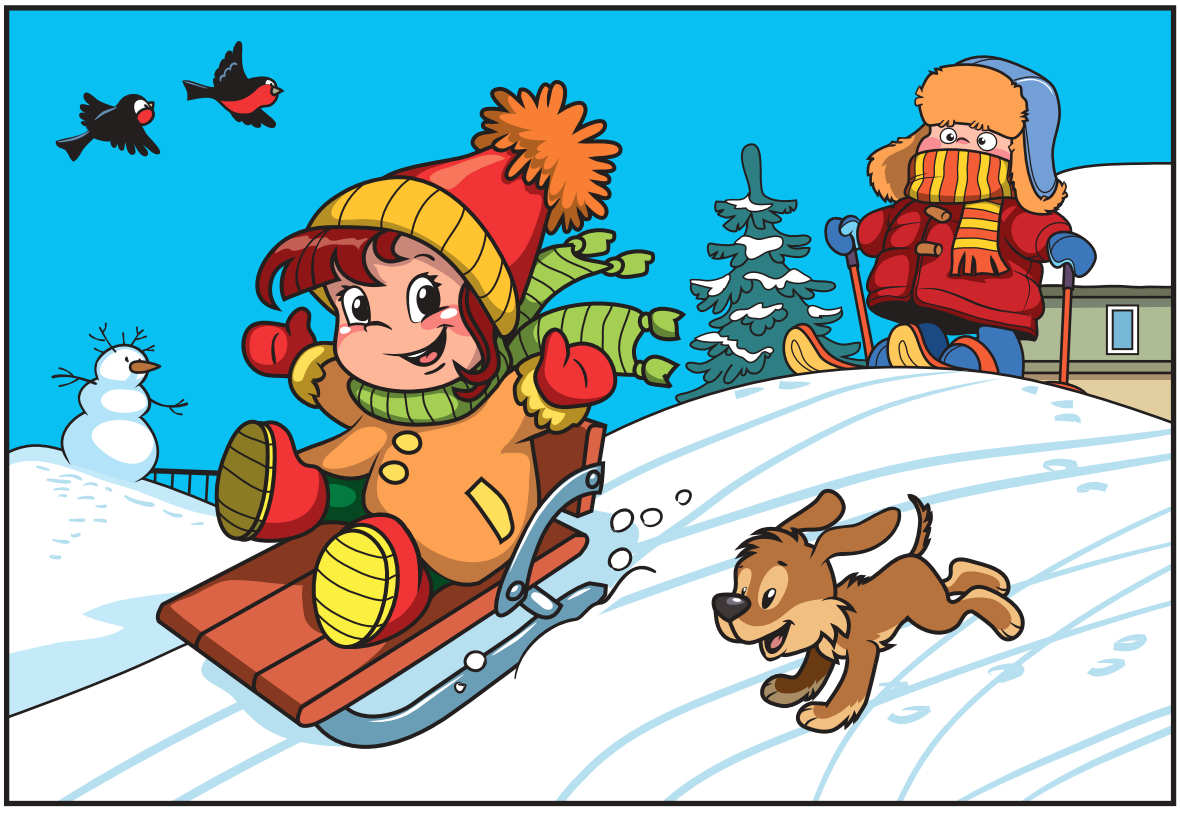

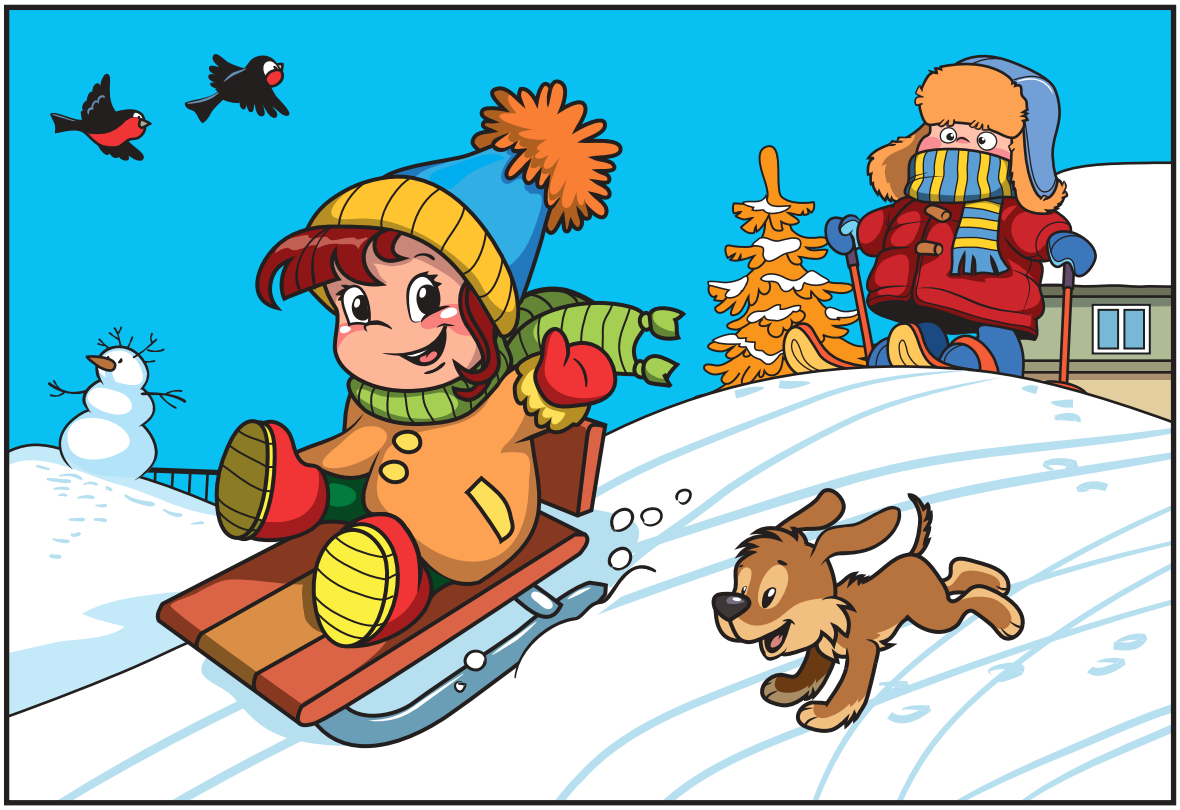

İki görsel arasındaki 11 farkı bulalım.

BAĞLA

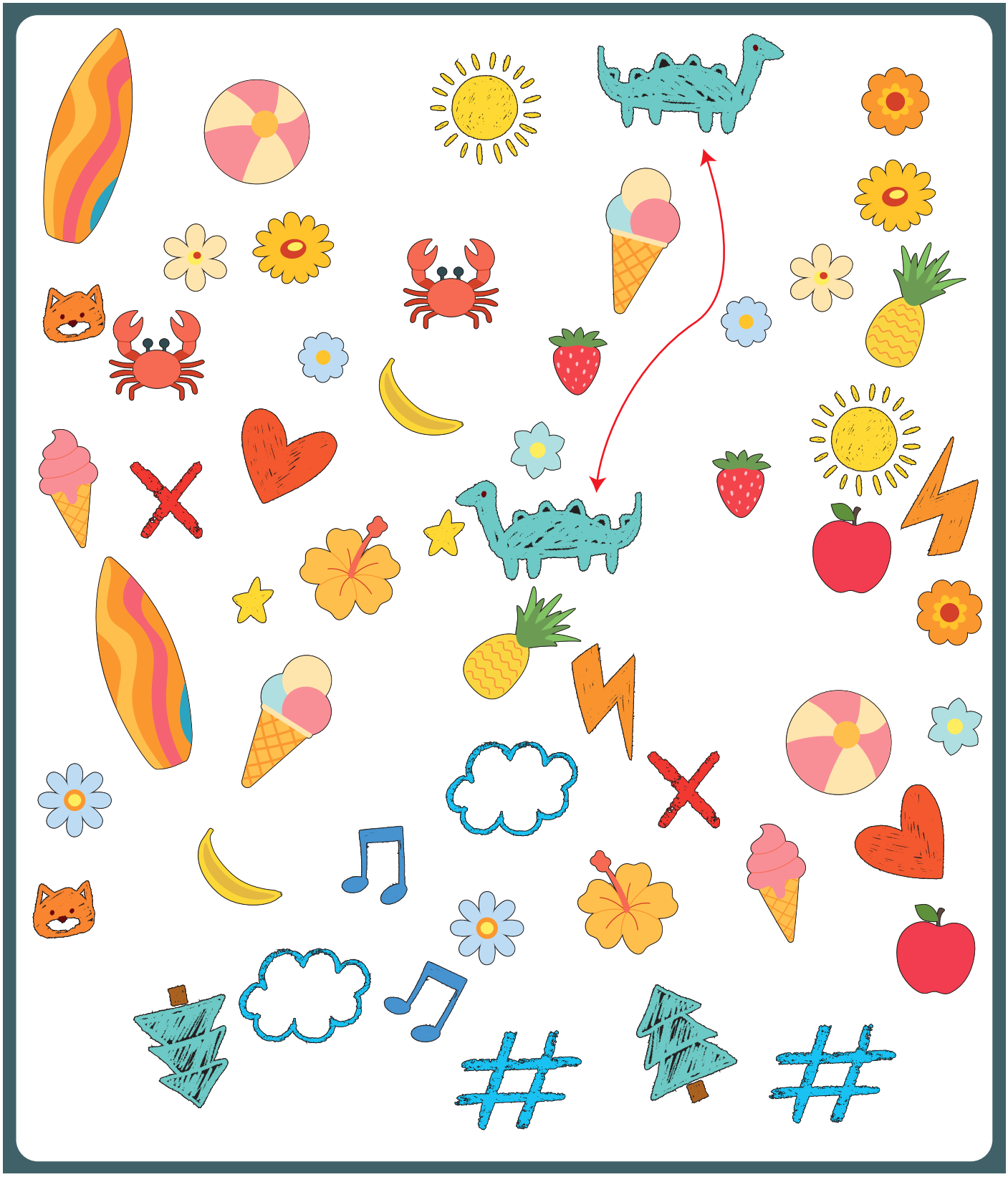

Eş nesneleri örnekteki gibi bağlayalım.

GRUPLANDIR

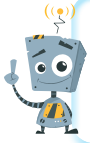

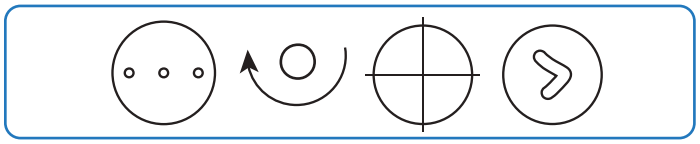

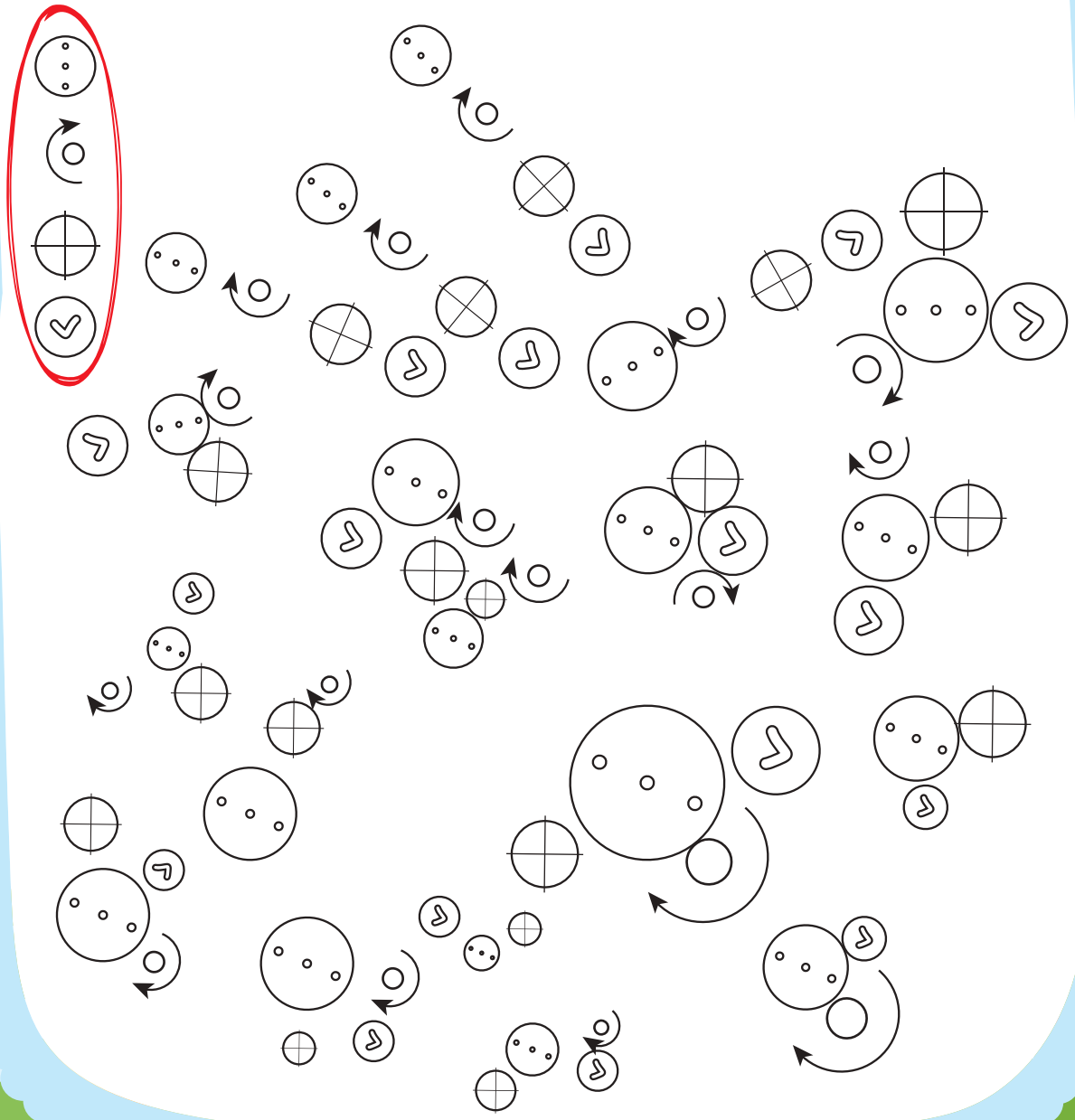

İçerisinde başta verilen dört sembolün de bulunduğu gruplar oluştu-rup örnekteki gibi yuvarlak içine alalım.

PARÇASINI BUL

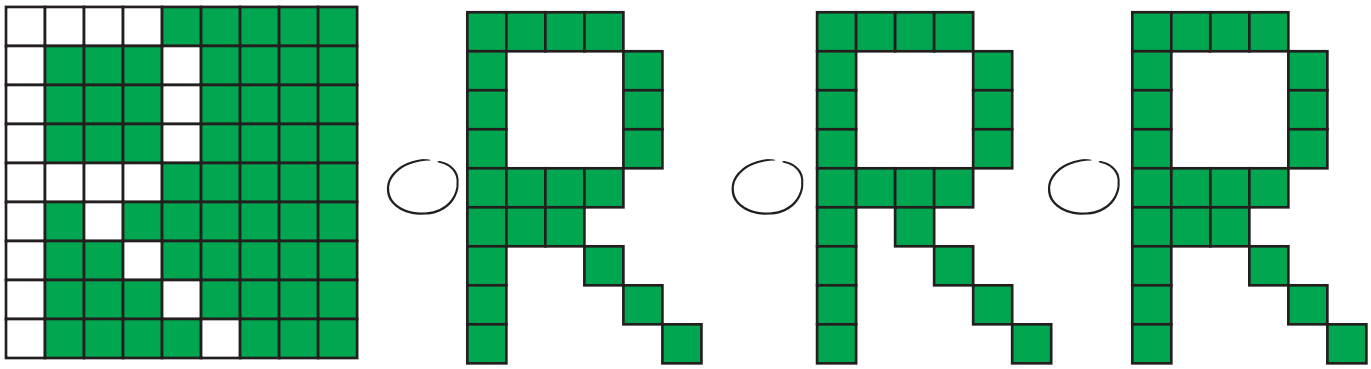

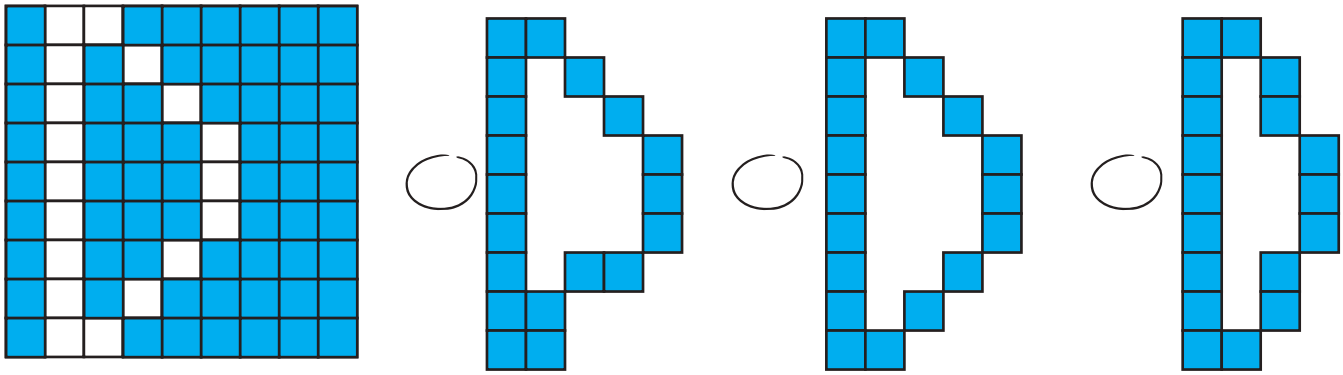

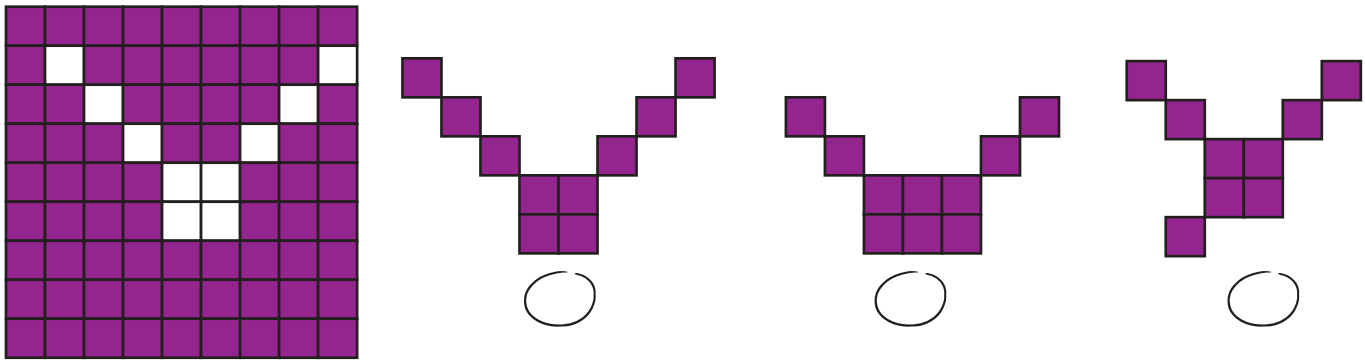

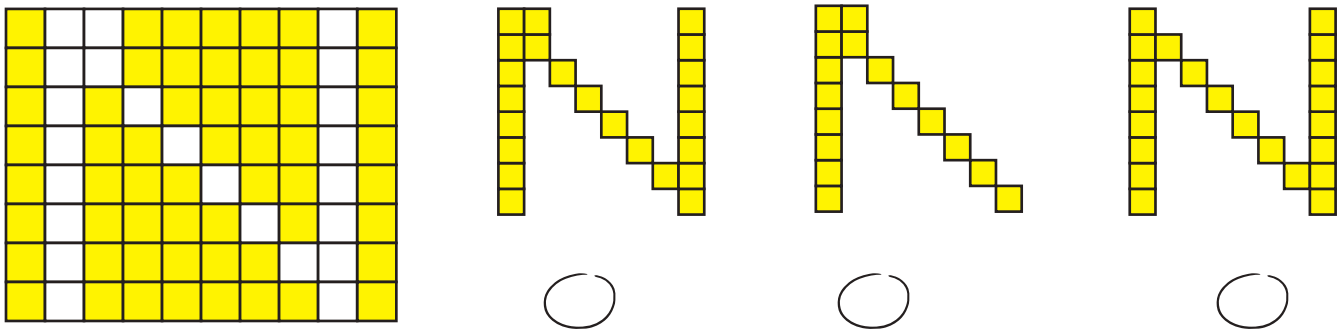

Başta verilen görseli tamamlayan parçayı işaretleyelim.

BUL BOYA

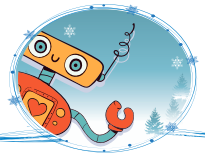

Başta verilen nesneleri aşağıda bulup aynı renge boyayalım.

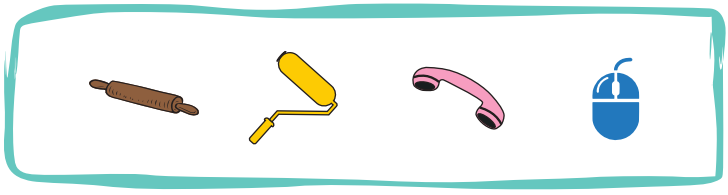

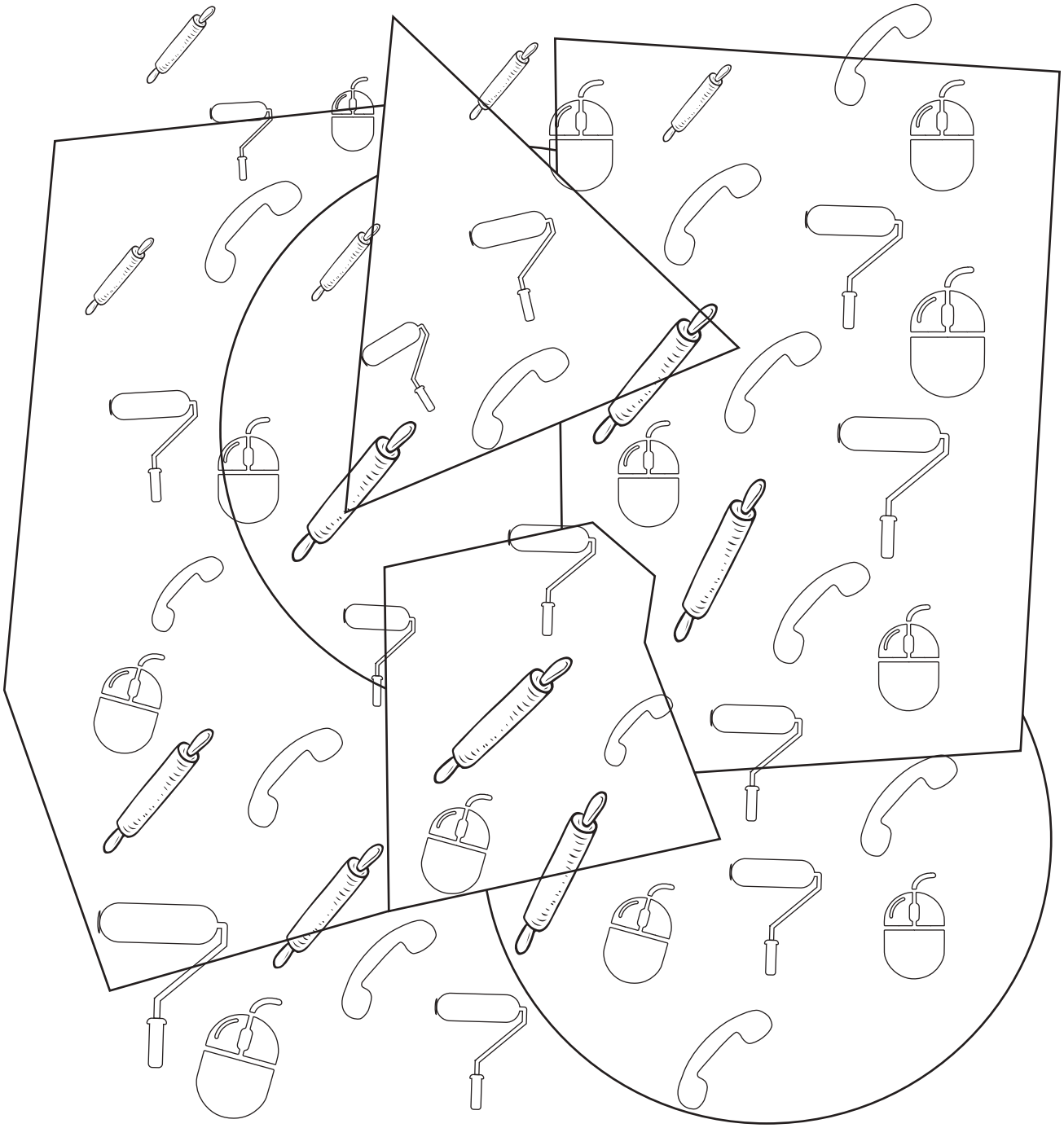

DESENİ ÇİZ

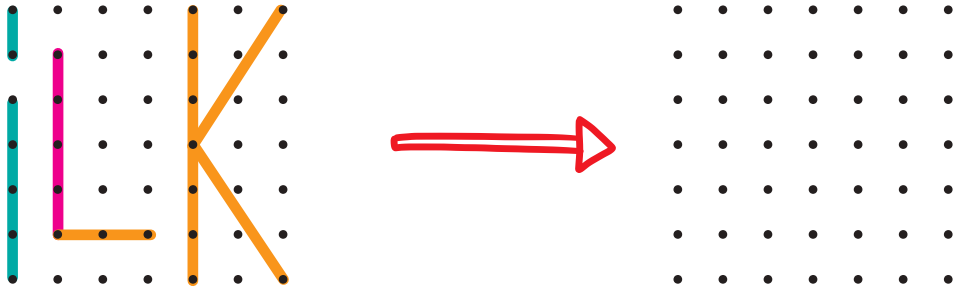

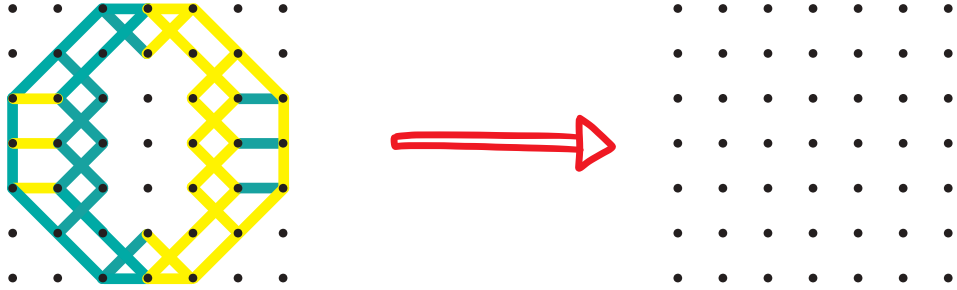

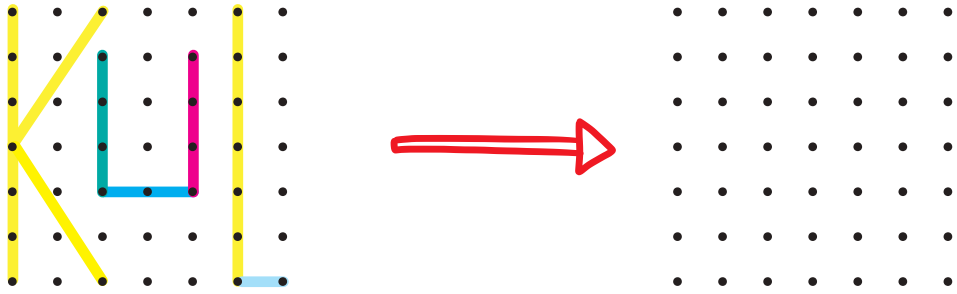

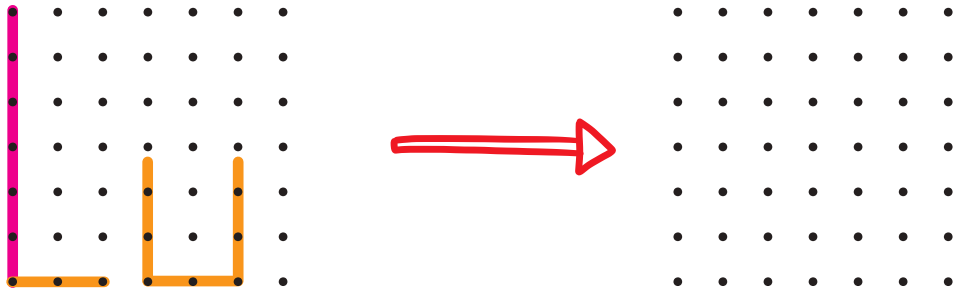

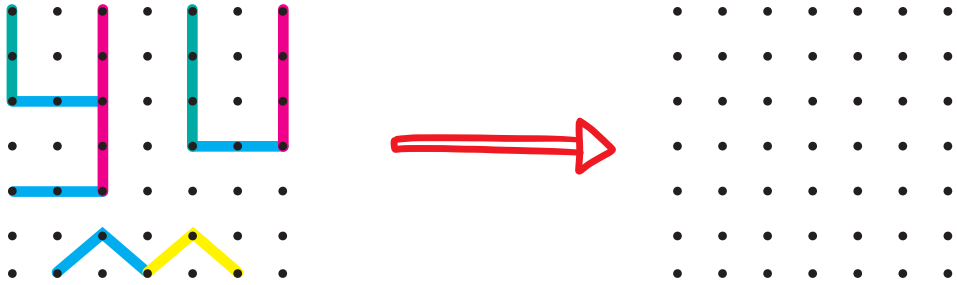

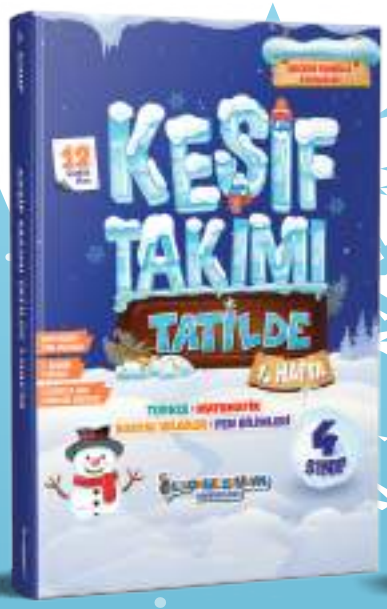

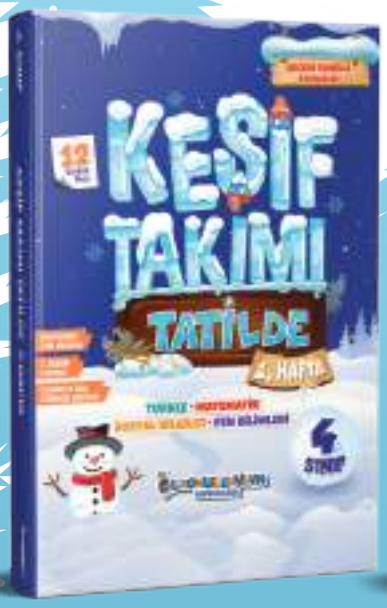

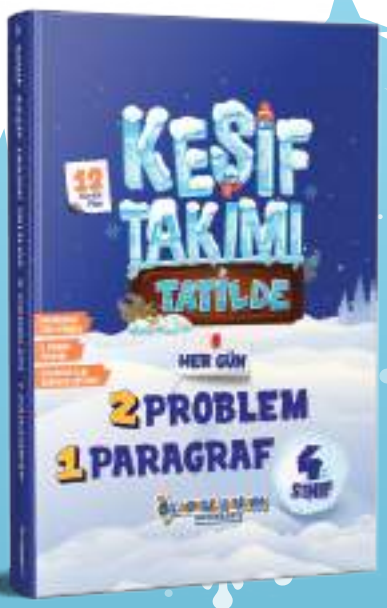

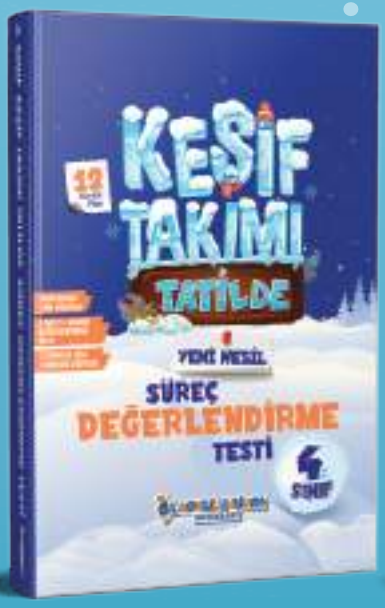

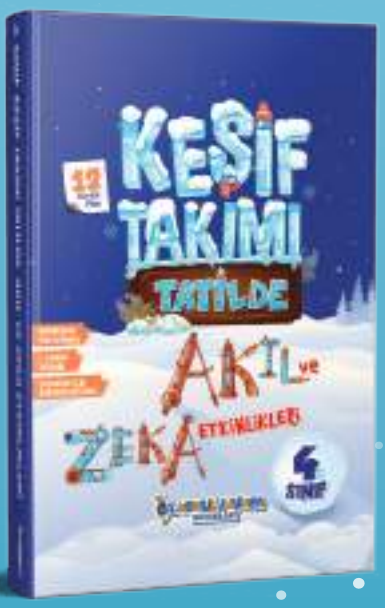

Noktalı alanda oluşturulan desenlerin aynısını gösterilen boş alana çizelim.

İlkokulluyum'un Dijital Dünyasını Keşfetmeye Hazır Mısın?

Kitaplarımızın zenginleştirilmiş dijital içeriklerine, konu anlatım videolarına, oyunlarına ve akıllı tahta uygulamalarına **www.ilkokulluyum.com** adresinden ulaşabilirsiniz.

İLKOKULLUYUM YAYINLARI

Ostim Osb Mah. 1220. Cad. No: 31-33 Yenimahalle/ANKARA
iletisim@ilkokulluyum.com
www.ilkokulluyumyayinlari.com
@ilkokulluyum
@ilkokulluyum

www.ilkokulluyum.com

ALO KİTAP
(312) 342 42 43